SCIENCE OLYMPIAD FOUNDATION

SAMPLE PAPER SYLLABUS 2018-19

CLASS **9**

NCO

SOF NATIONAL CYBER OLYMPIAD

Total Questions : 50 | Time : 1 hr.

PATTERN & MARKING SCHEME

Section	(1) Logical Reasoning	(2) Computers & IT	(3) Achievers Section
No. of Questions	10	35	5
Marks per Ques.	1	1	3

SYLLABUS

Section – 1 : Verbal and Non-Verbal Reasoning.

Section – 2 : Algorithms and Flowcharts in Programming, Visual Basic, Animations, HTML(Links, Anchors and Table tags), MS-Word, MS-Excel(Formula Auditing, Data Tools, Protecting and Sharing workbooks/worksheets, Working with cell range), MS-PowerPoint, Hardware, Software, Input & Output Devices, Memory & Storage Devices, Flash CS6, Communication Technology (Networking, Internet and Multimedia),Operating Systems(Types-Interactive (GUI based), Real Time and Distributed, Commonly used OS), Using Windows 7, Latest Developments in the field of IT.

Section – 3 : Higher Order Thinking Questions - Syllabus as per Section – 2.

Questions are based on Windows 7 and MS-Office 2010.

LOGICAL REASONING

1.

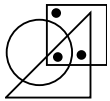

Select a figure from the options which does not satisfies the same conditions of placement of the dots as in Fig. (X).

Fig. (X)

(A) 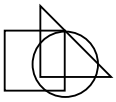

(B) 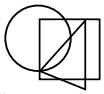

(C) 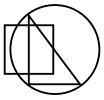

(D) 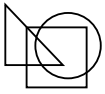

2. Study the set of numbers given below and answer the following question.

427 581 839 275 589

Which of the following numbers will be obtained if the second digit of the greatest number is subtracted from the second digit of the lowest number after adding five to each of the numbers?

(A) 1 (B) 2
(C) 3 (D) 4

3. 'MILD' is related to 'NKOH' in the same way as 'GATE' is related to _____.

(A) HCWI (B) HCWT
(C) HWCT (D) EYRC

4. If 'P + Q' means P is the brother of Q; 'P – Q' means P is the mother of Q; 'P × Q' means P is the sister of Q, then which of the following means 'M is the maternal uncle of R' ?

(A) M – R + K (B) M + K – R
(C) M + K + Q (D) M – K – R

5. Select a figure from the options which completes the figure matrix.

(A) 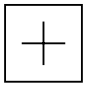

(B) 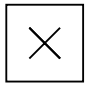

(C) 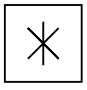

(D) 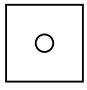

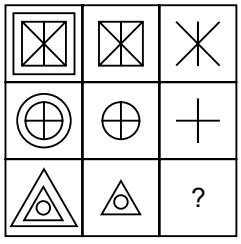

COMPUTERS AND INFORMATION TECHNOLOGY

6. A technique used to redirect a legitimate website's traffic to another illegitimate website in order to gain access to a user's personal information is known as _____.

(A) Phishing (B) Pharming
(C) Spamming (D) Clickjacking

7. Which of the following animation techniques involves the use of live humans as stop motion characters?

(A) Pixilation (B) Model animation
(C) Go animation (D) Mode animation

8. In Visual Basic, Hour() function ____.

(A) Takes a time value as argument
(B) Returns a whole number between 0 and 23
(C) Represents the hour of the day
(D) All of these

9. What does a disc defragmenter do?
(A) It is a utility program that facilitates compression of files so that they occupy less storage space.
(B) It is a utility program that minimizes the time taken by the hard disk to read up 'split' files. It does so by rearranging the files and free space on your computer so that files are stored in contiguous memory.
(C) It is a utility program that facilitates the backing up of the disk.
(D) It is a utility program used for creating and editing text file.

10. What does OCR stand for?
(A) Optical Character Render
(B) Optical Character Recognition
(C) Operational Character Reader
(D) Only Character Reader

11. Match the following.

1.	Scanner	A.	Input Device
2.	OCR	B.	Output Device
3.	Light pen		
4.	Plotter		
5.	Printer		

(A) 1A, 2B, 3A, 4B, 5A (B) 1A, 2A, 3A, 4B, 5B
(C) 1A, 2A, 3B, 4B, 5B (D) 1A, 2B, 3A, 4B, 5B

12. What are the two important categories of resident virus?
(A) Fast infectors, slow infectors
(B) Macro infectors, micro infectors
(C) Primary infectors, secondary infectors
(D) Attachment infectors, e-mail infectors

13. Which of the following symbols will be used to end the flowchart?
(A) 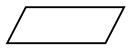 (B) 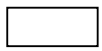
(C) 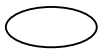 (D) 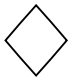

ACHIEVERS SECTION

14. What would be the output of the given HTML code?

```
<html>
<body>
<ol>
    <li> Sequence </li>
    <li type = "i"> Selection </li>
    <li> Decision </li>
</ol>
</body>
</html>
```

(A) I. Sequence
ii. Selection
iii. Decision
(B) 1. Sequence
ii. Selection
iii. Decision
(C) 1. Sequence
ii. Selection
3. Decision
(D) 1. Sequence
i. Selection
ii. Decision

15. Which of the following codes will add two numbers and display the sum in TextBox1 in Visual Basic? (Assume that the Name property of the TextBox is Text1)

(A)
```
Private Sub Command1_Click ( )
Dim Num1, Num2, Result As Int
Num 1 = 5;
Num 2 = 8;
Result = Num1 + Num2;
Text1.Val = Result;
End Sub
```

(B)
```
Private Sub Command1_Click ( )
Dim Num1, Num2, Result As Integer
Num1 = 5
Num2 = 8
Result = Num1 + Num2
Text1.Text = Result
End Sub
```

(C)
```
Private Sub Command1_Click ( )
Dim Num 1, Num 2, Result as Integer
Result = Num 1 + Num 2
Text1.Val = Result
End Sub
```

(D)
```
Private Sub Command1_Click ( )
Dim Num1, Num2, Result As Int
Num1 = 5;
Num2 = 8;
Result = Num1 + Num2;
Val (Text 1. Text) = Result
End Sub
```

SPACE FOR ROUGH WORK

ANSWERS

NCO – 1. (C) 2. (D) 3. (A) 4. (B) 5. (D) 6. (B) 7. (A) 8. (D) 9. (B) 10. (B) 11. (B) 12. (A) 13. (C) 14. (C) 15. (B)